Name _____ Date _____

Matching Mixed Coins to Their Value

Draw a line to match the coins to their value.

1. 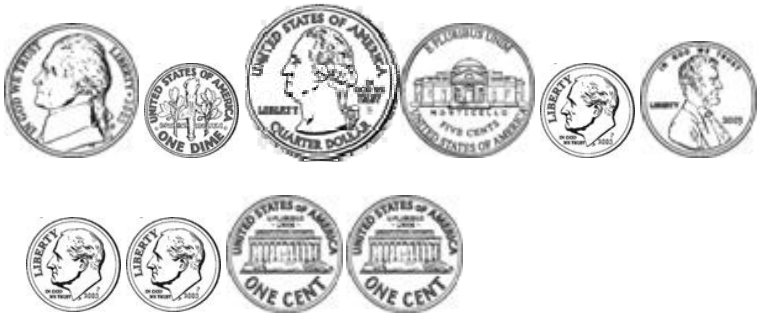

54 ¢

2. 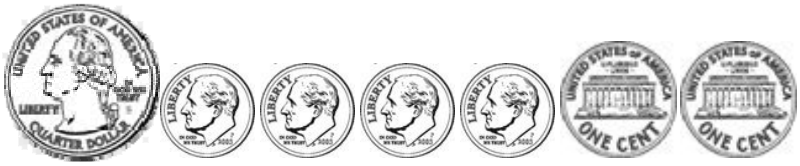

78 ¢

3. 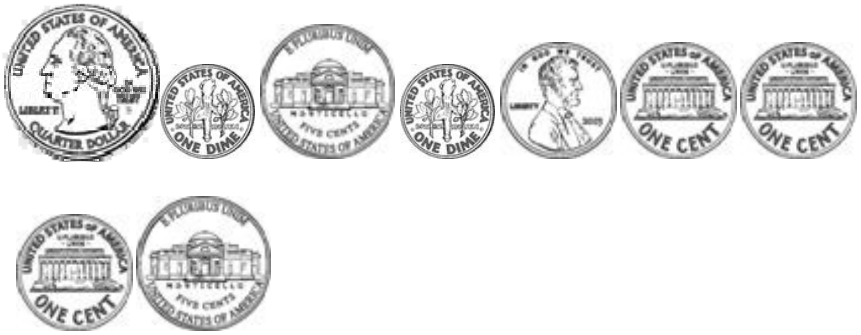

67 ¢

4. 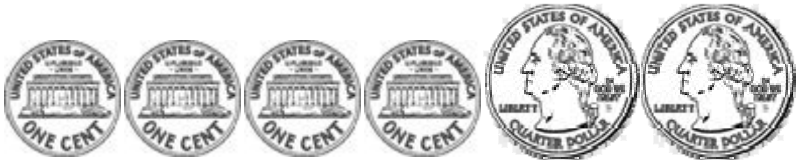

59 ¢

© This math worksheet is from www.teach-nology.com

Name _____ Date _____

Answer Key

1. 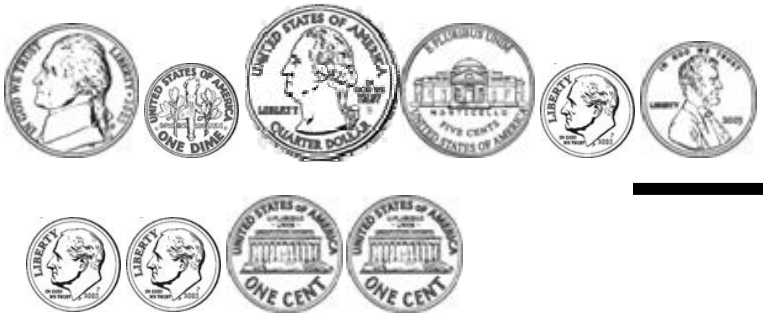

2. 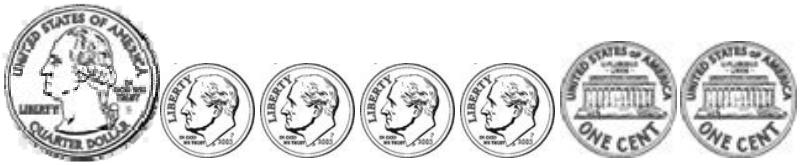

3. 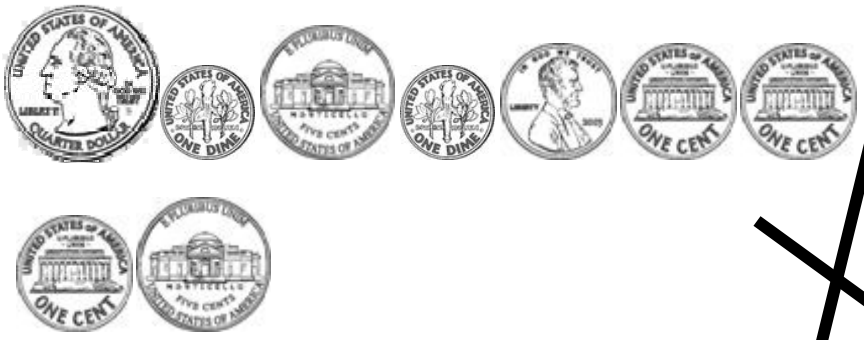

4. 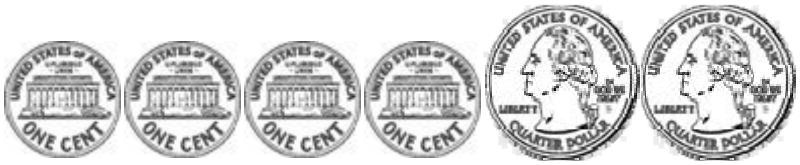

54 ¢

78 ¢

67 ¢

59 ¢

© This math worksheet is from www.teach-nology.com