Name _____ Date _____

Estimating Weight Version 4

Circle the estimated weight the appropriately represents each object.

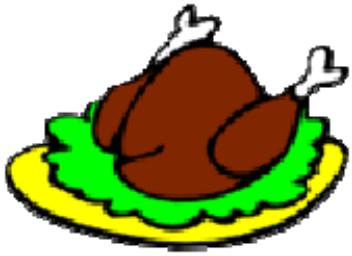	2 ounces 15 pounds
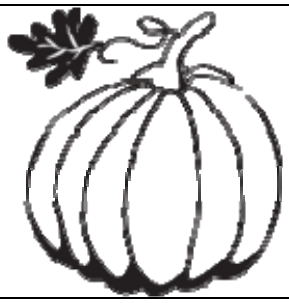	3 ounces 20 pounds
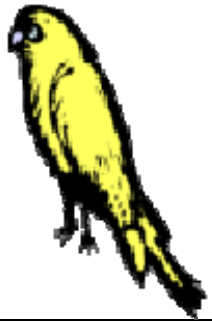	10 ounces 6 pounds
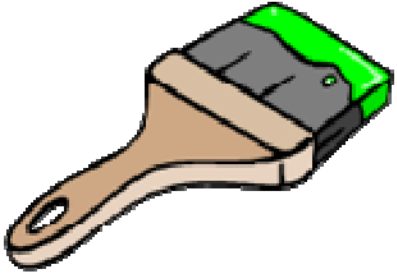	6 ounces 50 pounds
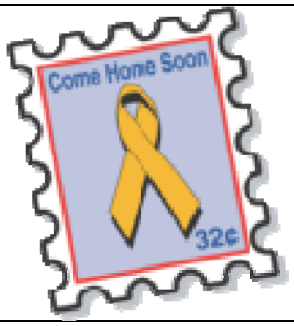	1 ounce 6 pounds

©This estimation worksheet is from www.teach-nology.com

Name _____ Date _____

Estimating Weight Version 4 Answer Key

1. 15 pounds

2. 20 pounds

3. 6 pounds

4. 6 ounces

5. 1 ounce

©This estimation worksheet is from www.teach-nology.com